Name _____ Date _____ Class _____

LESSON 7-1

Practice C

Exponential Functions, Growth, and Decay

Tell whether the function shows growth or decay. Then graph.

1.

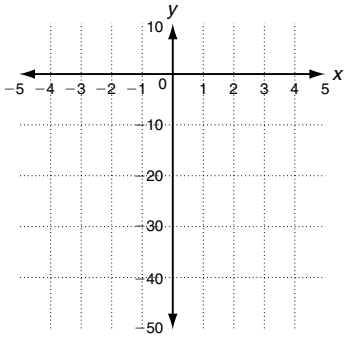

$j(x) = -3(0.04)^x$

_____

2.

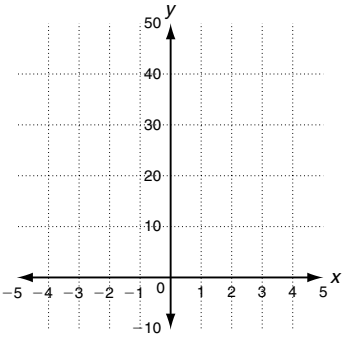

$k(x) = 5(1.4)^x$

_____

3.

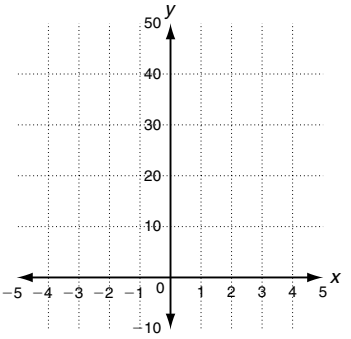

$p(x) = 0.25(6)^x$

_____

Tell whether the function is an exponential function. Write *yes* or *no*.

4. $f(x) = -2x^5 - 9$

_____

5. $g(x) = -0.2(5)^x$

_____

6. $h(x) = 10(2.2)^x$

_____

Solve.

7. Colleen's station wagon is depreciating at a rate of 9% per year. She paid $24,500 for it in 2002. What will the car be worth in 2008 to the nearest hundred dollars? _____

8. Kyle estimates that his business is growing at a rate of 5% per year. His profits in 2005 were $67,000. Estimate his profits for 2010 to the nearest hundred dollars. _____

9. A parcel of land Jason bought in 2000 for $100,000 is appreciating in value at a rate of about 4% each year.

a. Write a function to model the appreciation of the value of the land.

_____

b.

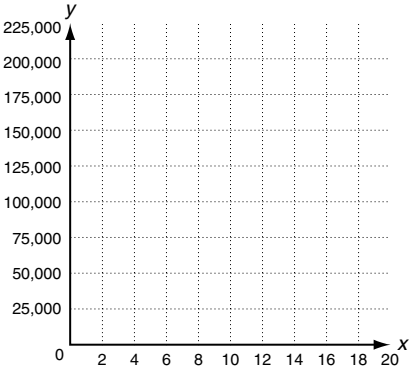

Graph the function.

c. In what year will the land double its value?

_____

Copyright © by Holt, Rinehart and Winston.
All rights reserved.

LESSON 7-1

Practice A

Exponential Functions, Growth, and Decay

Complete each statement.

1. A function of the form $f(x) = ab^x$ is called an exponential function when b is greater than 1. **Growth**
2. A function of the form $f(x) = ab^x$ is called an exponential function when b is a number between 0 and 1. **Decay**

Tell whether the function shows growth or decay. Then graph.

3. $f(x) = 3(2.5)^x$
   a. Find the value of the base. **2.5**
   b. Does the function show growth or decay? **Growth**
   c. Make a table of values for the function.

x	−2	−1	0	1	2	3
$f(x)$	0.48	1.2	3	7.5	18.75	46.875

   d.

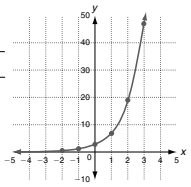

Graph the function.

4.

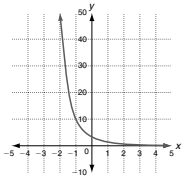

$g(x) = 2(0.2)^x$ **Decay**

5.

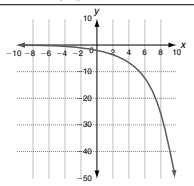

$j(x) = -(1.5)^x$ **Growth**

Solve.

6. Some real estate agents estimate that the value of a house could increase about 4% each year.
   a. Write a function to model the growth in value for a house valued at $100,000.
   $y = 100{,}000(1.04)^x$
   b.

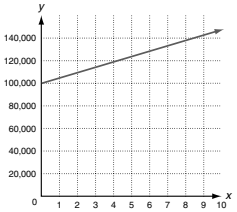

Graph the function.
   c. A house is valued at $100,000 in 2005. Predict the year its value will be at least $130,000.
   2012

Copyright © by Holt, Rinehart and Winston. All rights reserved.

LESSON 7-1

Practice B

Exponential Functions, Growth, and Decay

Tell whether the function shows growth or decay. Then graph.

1.

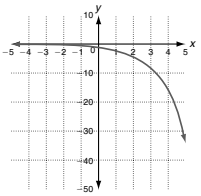

$g(x) = -(2)^x$ **Growth**

2.

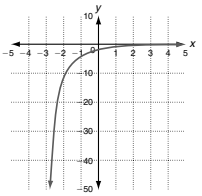

$h(x) = -0.5(0.2)^x$ **Decay**

3.

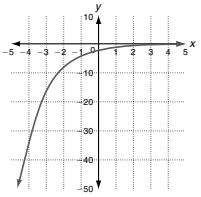

$j(x) = -2(0.5)^x$ **Decay**

4.

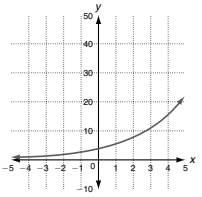

$p(x) = 4(1.4)^x$ **Growth**

Solve.

5. A certain car depreciates about 15% each year.
   a. Write a function to model the depreciation in value for a car valued at $20,000.
   $y = 20{,}000(0.85)^x$
   b.

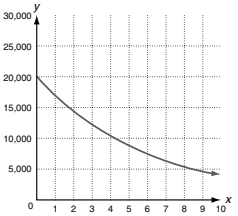

Graph the function.
   c. Suppose the car was worth $20,000 in 2005. What is the first year that the value of this car will be worth less than half of that value?
   2010

Copyright © by Holt, Rinehart and Winston. All rights reserved.

LESSON 7-1

Practice C

Exponential Functions, Growth, and Decay

Tell whether the function shows growth or decay. Then graph.

1.

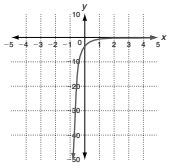

$j(x) = -3(0.04)^x$ **Decay**

2.

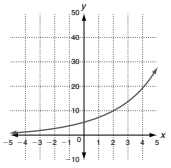

$k(x) = 5(1.4)^x$ **Growth**

3.

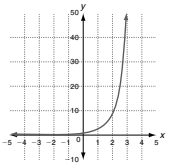

$p(x) = 0.25(6)^x$ **Growth**

Tell whether the function is an exponential function. Write *yes* or *no*.

4. $f(x) = -2x^5 - 9$ **No**
5. $g(x) = -0.2(5)^x$ **Yes**
6. $h(x) = 10(2.2)^x$ **Yes**

Solve.

7. Colleen's station wagon is depreciating at a rate of 9% per year. She paid $24,500 for it in 2002. What will the car be worth in 2008 to the nearest hundred dollars? **$13,900**
8. Kyle estimates that his business is growing at a rate of 5% per year. His profits in 2005 were $67,000. Estimate his profits for 2010 to the nearest hundred dollars. **$85,500**
9. A parcel of land Jason bought in 2000 for $100,000 is appreciating in value at a rate of about 4% each year.
   a. Write a function to model the appreciation of the value of the land.
   $y = 100{,}000(1.04)^x$
   b.

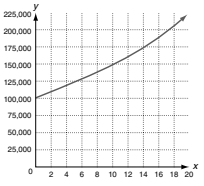

Graph the function.
   c. In what year will the land double its value?
   2018

Copyright © by Holt, Rinehart and Winston. All rights reserved.

LESSON 7-1

Reteach

Exponential Functions, Growth, and Decay

The **base** of an exponential function indicates whether the function shows growth or decay.

Exponential function: $f(x) = ab^x$

- a is a constant
- b is the base. The base is a constant.
  If $0 < b < 1$, the function shows decay.
  If $b > 1$, the function shows growth.
- x is an exponent.

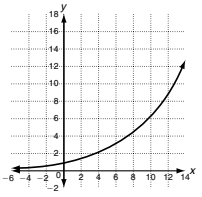

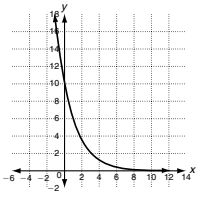

$f(x) = 1.2^x$	$g(x) = 10(0.6^x)$
$a = 1$	$a = 10$
$b = 1.2$	$b = 0.6$
$b > 1$, so the function shows *exponential growth.*	$0 < b < 1$, so the function shows *exponential decay.*

Tell whether each function shows growth or decay. Then graph.

1.

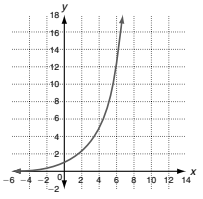

$h(x) = 0.8(1.6^x)$

   $a =$ **0.8** $b =$ **1.6**

   $h(x)$ shows exponential growth.

2.

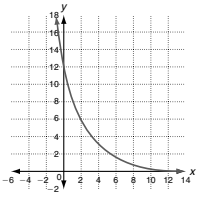

$p(x) = 12(0.7^x)$

   $a =$ **12** $b =$ **0.7**

   $p(x)$ shows exponential decay.

Copyright © by Holt, Rinehart and Winston. All rights reserved.

Copyright © by Holt, Rinehart and Winston. All rights reserved.