Name _____ Date _____ Class _____

LESSON 1-6

Practice A

Relations and Functions

Complete each sentence to make a true statement.
The first one has been done for you.

1. The domain of a relation corresponds to the ___x___-values in the ordered pairs.

2. The range of a relation corresponds to the _____-values in the ordered pairs.

Give the domain and range for each relation.

3.

Daily CD Sales	
Day	**CDs Sold**
Mon	287
Tue	395
Wed	128
Thu	326
Fri	649

Domain: {Mon, Tue, Wed, Thu, Fri};

Range: {287, 395, 128, 326, 649}

4.

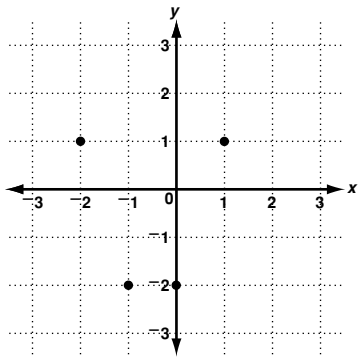

Domain: {−2, −1, 0, 1};

Range: {1, −2}

Is each relation a function? Write *yes* or *no*.

5. {(2, 3), (5, 4), (0, 3), (4, 1)}

_____

6.

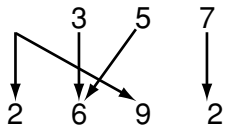

_____

Is each relation a function? Use the vertical-line test.
Write *yes* or *no*.

7.

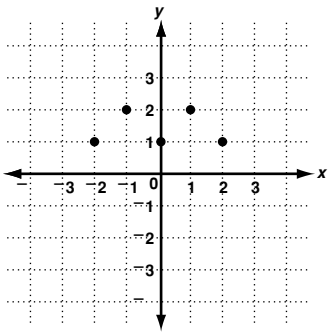

_____

8.

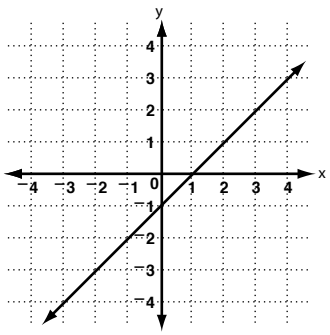

_____

9.

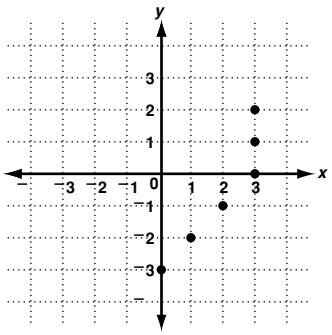

_____

Copyright © by Holt, Rinehart and Winston.
All rights reserved.

Name _____ Date _____ Class _____

LESSON 1-6

Practice A

Relations and Functions

Complete each sentence to make a true statement.
The first one has been done for you.

1. The domain of a relation corresponds to the ___x___-values in the ordered pairs.

2. The range of a relation corresponds to the ___y___-values in the ordered pairs.

Give the domain and range for each relation.

3.

Daily CD Sales	
Day	**CDs Sold**
Mon	287
Tue	395
Wed	128
Thu	326
Fri	649

Domain: {Mon, Tue, Wed, Thu, Fri};

Range: {287, 395, 128, 326, 649}

4.

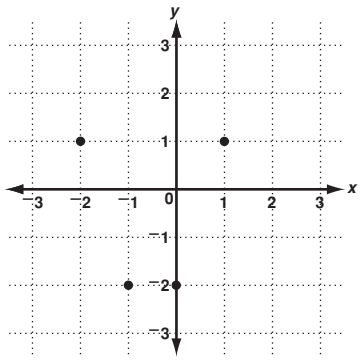

Domain: {−2, −1, 0, 1};

Range: {1, −2}

Is each relation a function? Write *yes* or *no*.

5. {(2, 3), (5, 4), (0, 3), (4, 1)}

Yes

6.

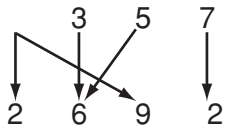

No

Is each relation a function? Use the vertical-line test.
Write *yes* or *no*.

7.

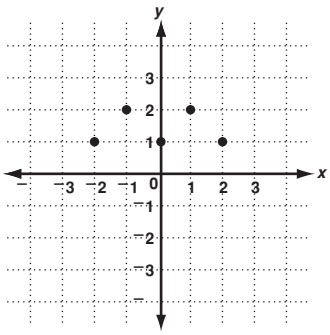

yes

8.

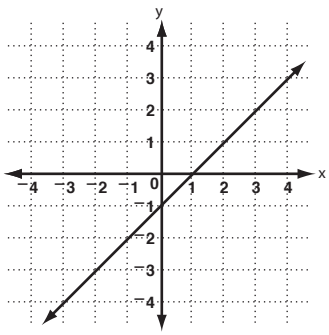

yes

9.

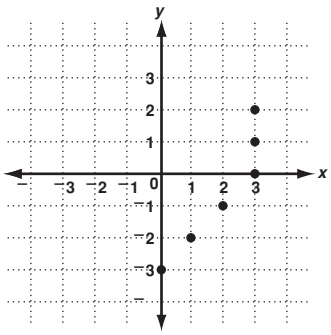

no

Copyright © by Holt, Rinehart and Winston.
All rights reserved.